Černý na tahu

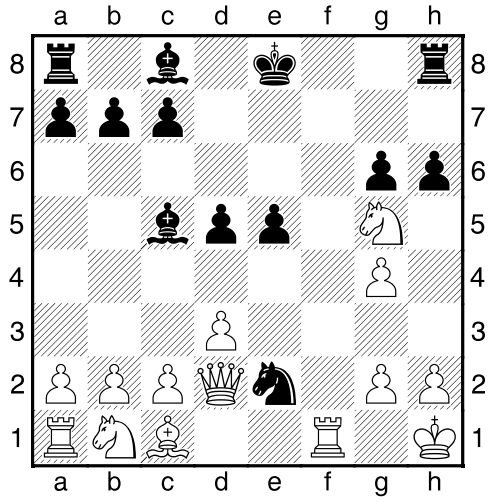

Černý na tahu

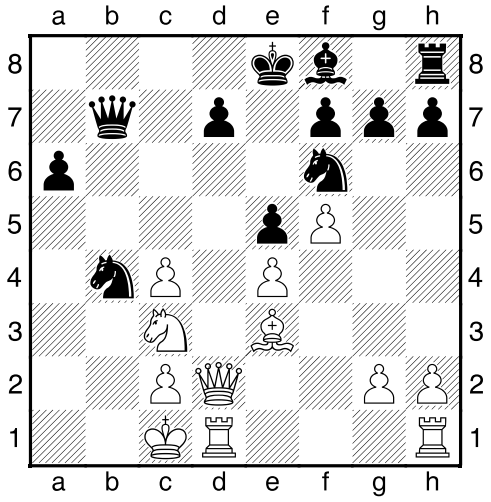

Černý na tahu

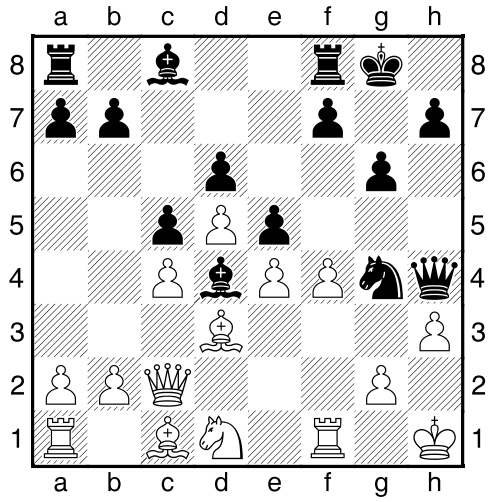

Černý na tahu

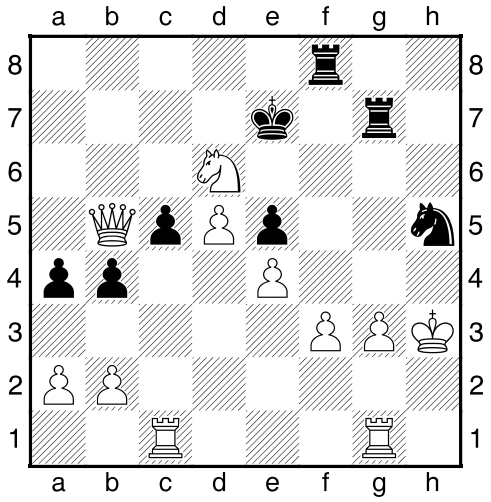

Černý na tahu

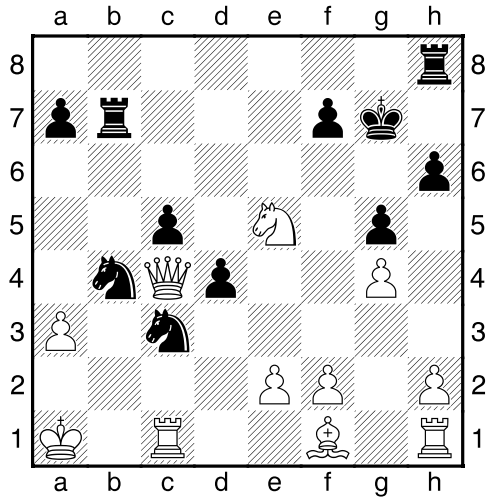

Černý na tahu

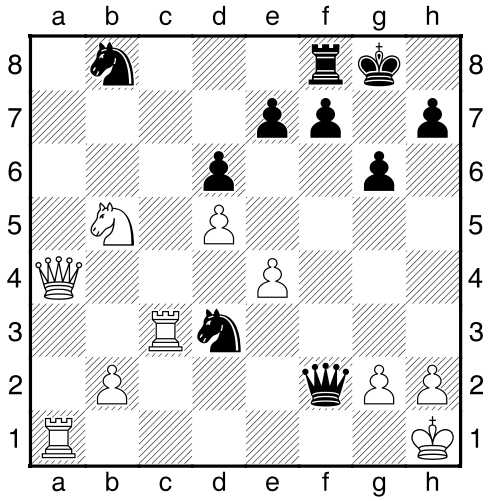

Malí Rusáci, List 098, mat 2.tahem – matuje věž

Bílý na tahu

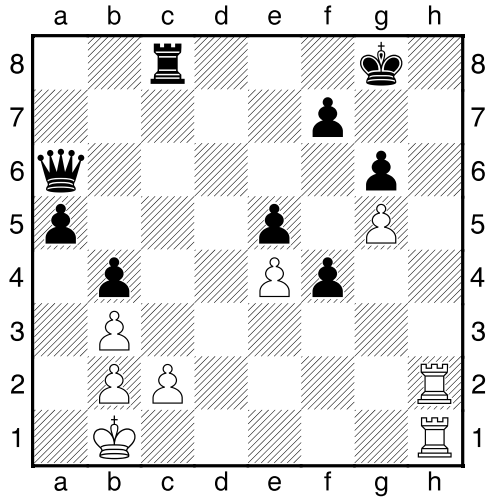

Bílý na tahu

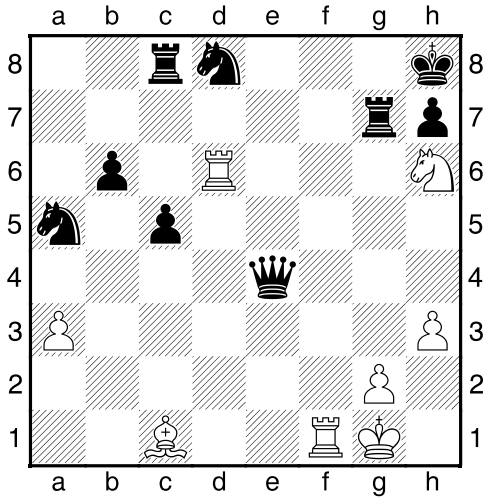

Bílý na tahu

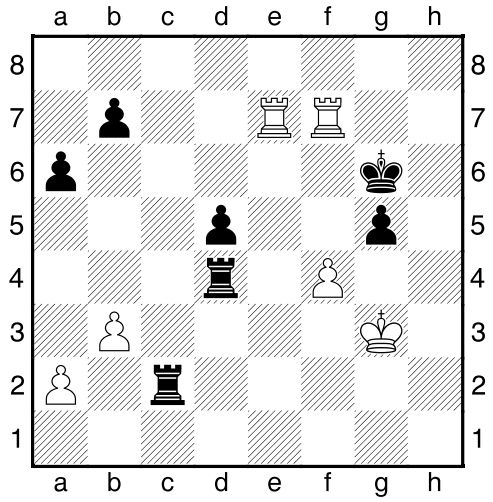

Bílý na tahu

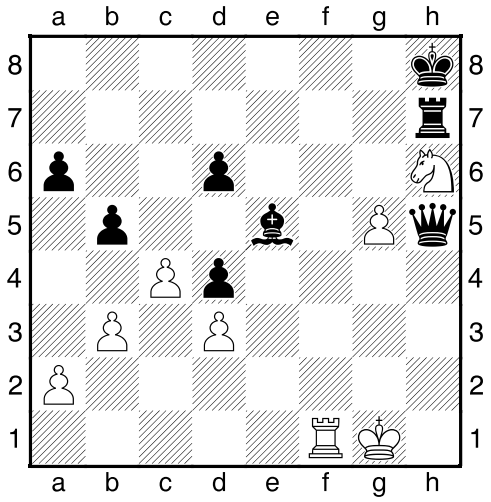

Bílý na tahu

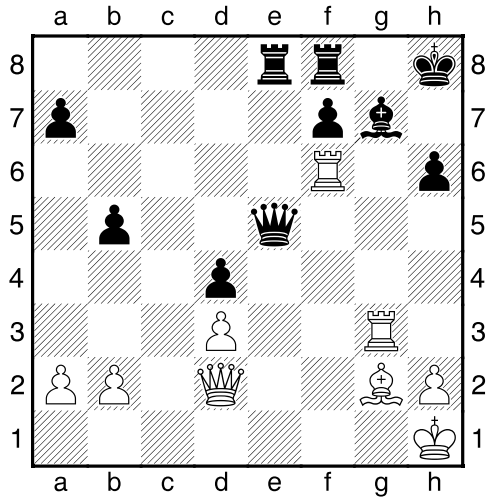

Bílý na tahu

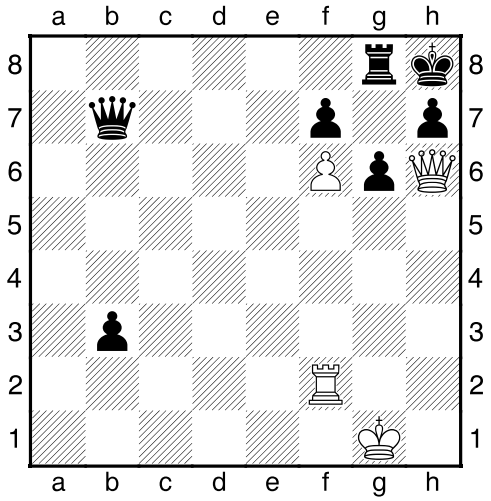

<u>HRADIŠTĚ C, DÚ13a, 30.11.2018,</u>
<u>Taktika a koncovky</u>
(ŠK Biolek 007,3)

!!! Pod každý diagram napište první tah a jak partie dopadne !!!
(navíc můžete v diagramech označit KP)
strana 3/3

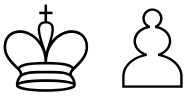

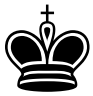

1.

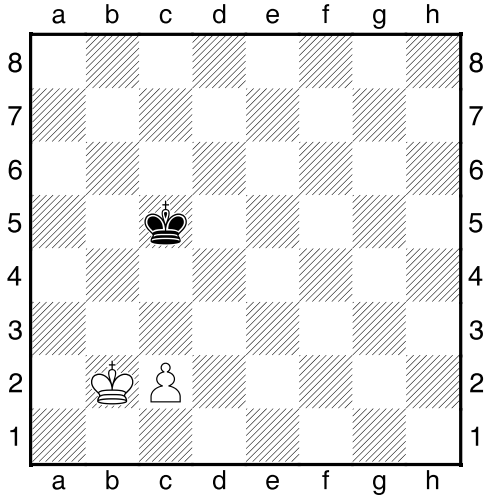

příklad Bílý na tahu

2.

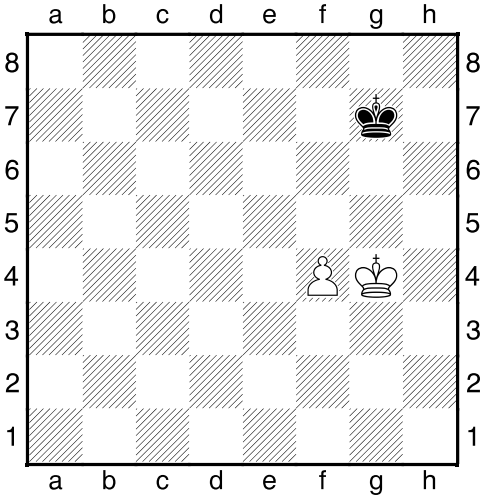

příklad Bílý na tahu

3.

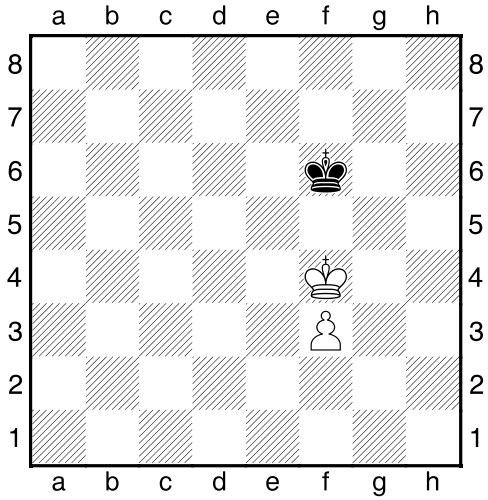

příklad Bílý na tahu

4.

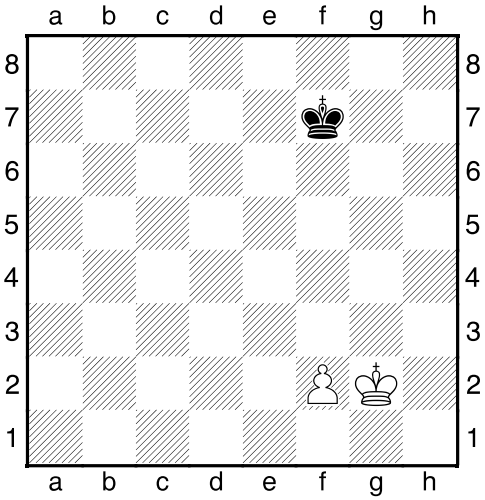

příklad Bílý na tahu