Malí Rusáci, List 019, co byste zahráli?

Bílý na tahu

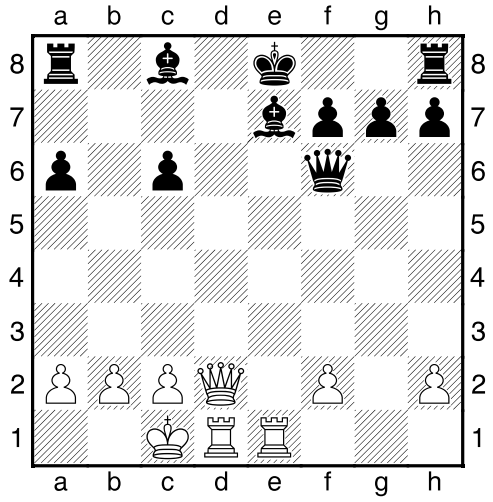

Bílý na tahu

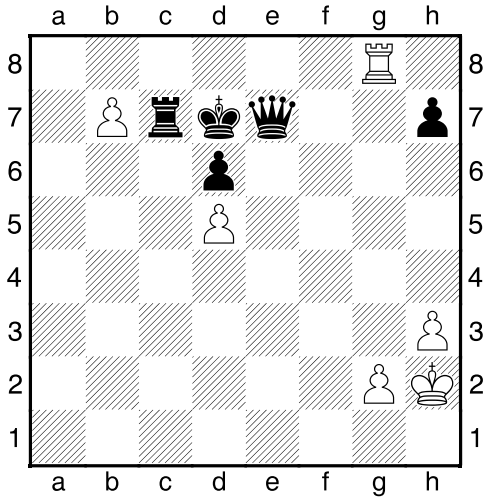

Bílý na tahu

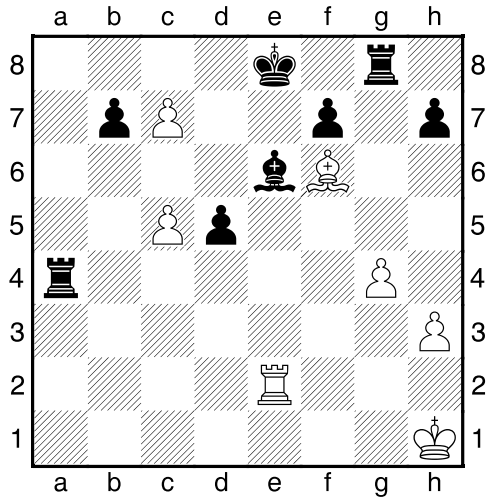

Bílý na tahu

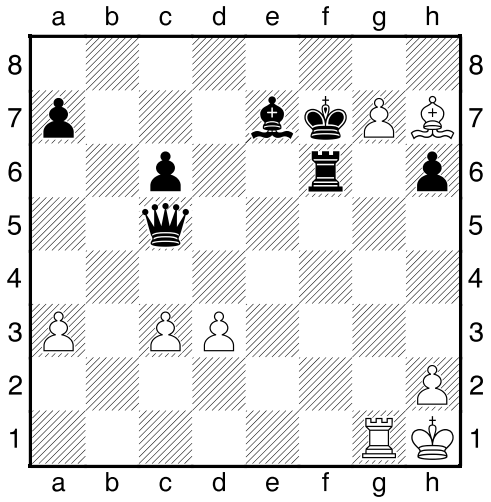

Bílý na tahu

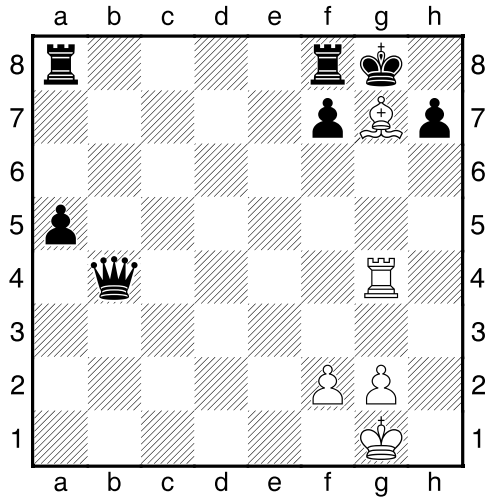

Bílý na tahu

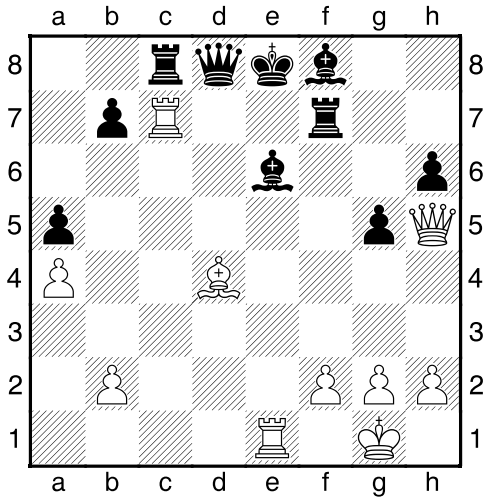

Bílý na tahu

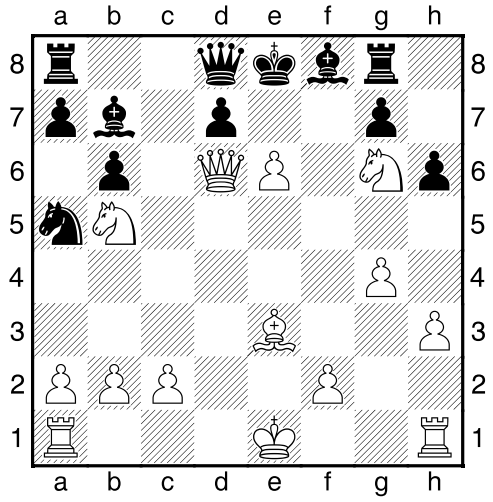

Černý na tahu

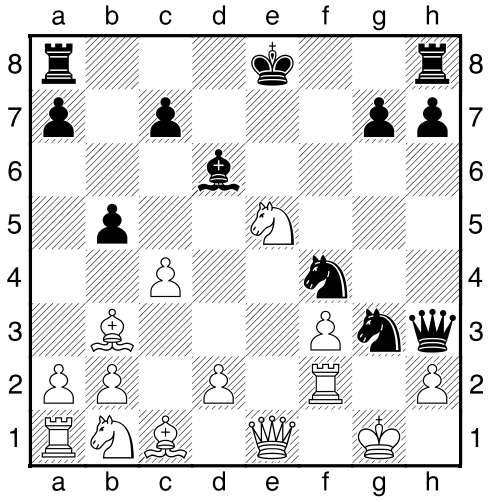

Černý na tahu

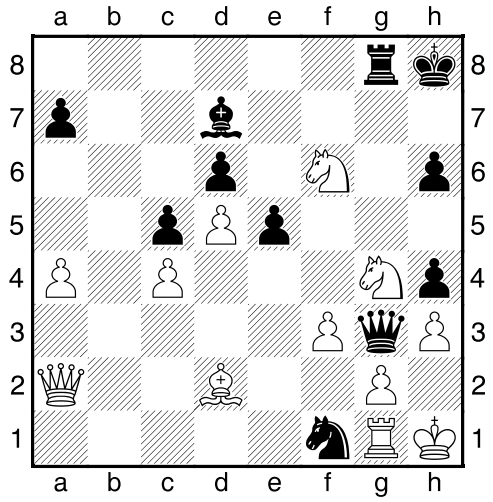

Černý na tahu

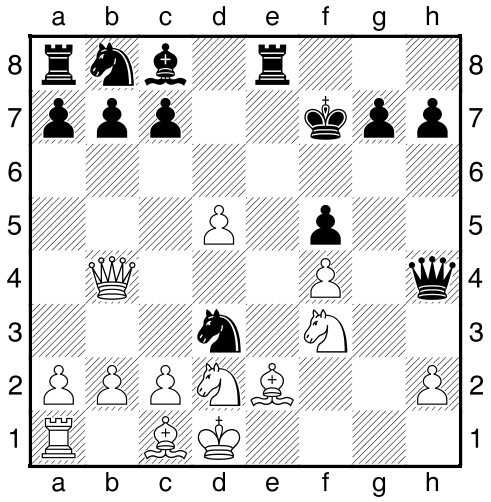

Černý na tahu

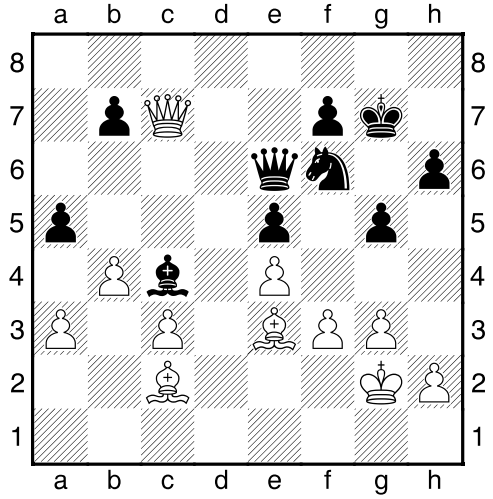

Černý na tahu

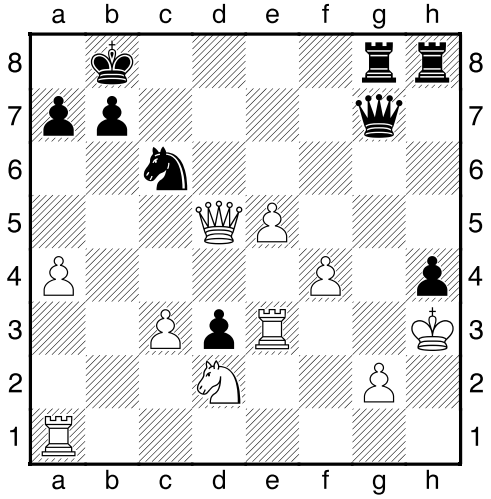

<u>HRADIŠTĚ C, DÚ18a, 18.01.2019,</u>
<u>Taktika a koncovky</u>
(ŠK Biolek 007,3)

!!! Pod každý diagram napište první tah a jak partie dopadne !!!
(navíc můžete v diagramech označit KP)
strana 3/3

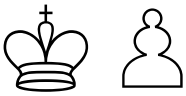

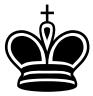

1.

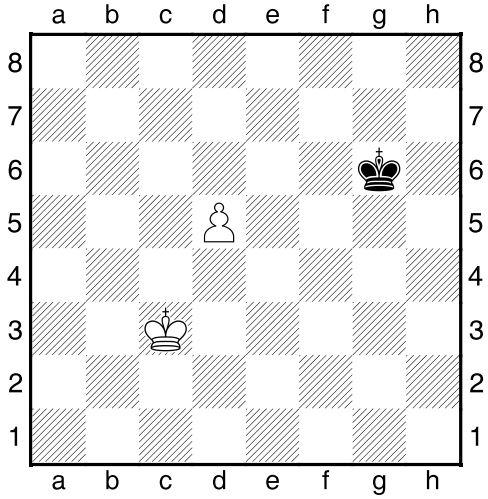

příklad Bílý na tahu

2.

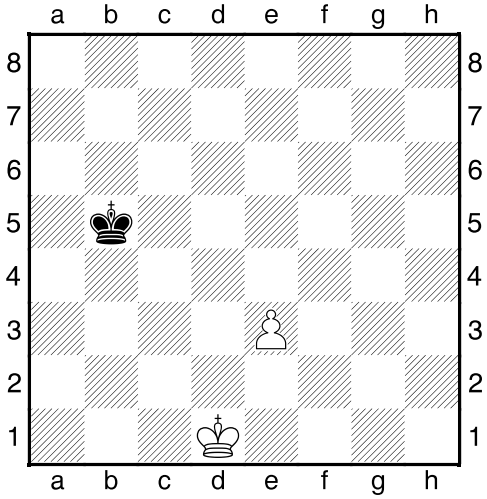

příklad Bílý na tahu

3.

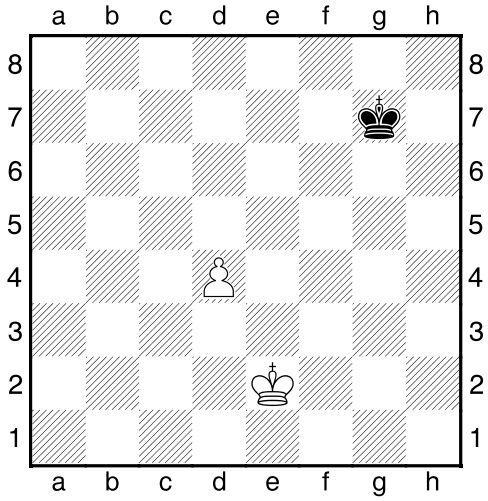

příklad Černý na tahu

4.

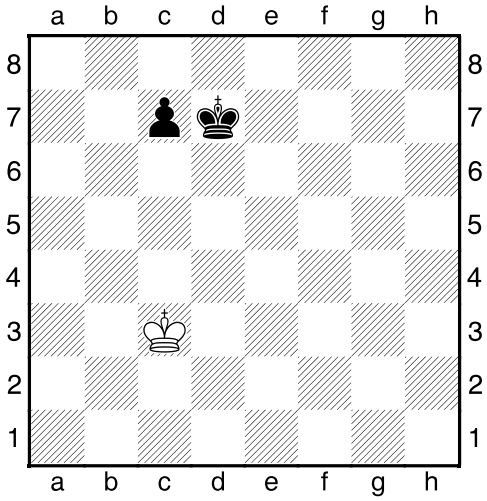

příklad Černý na tahu