Bílý na tahu

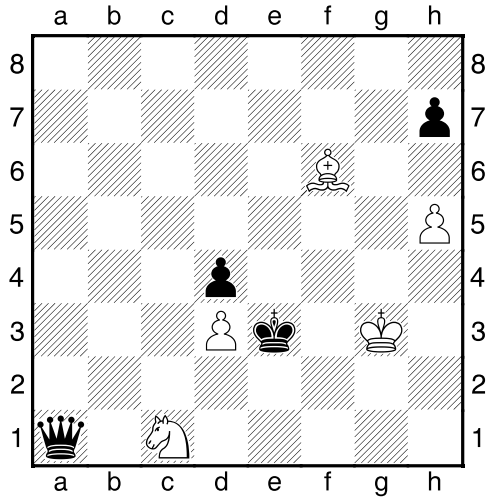

Bílý na tahu

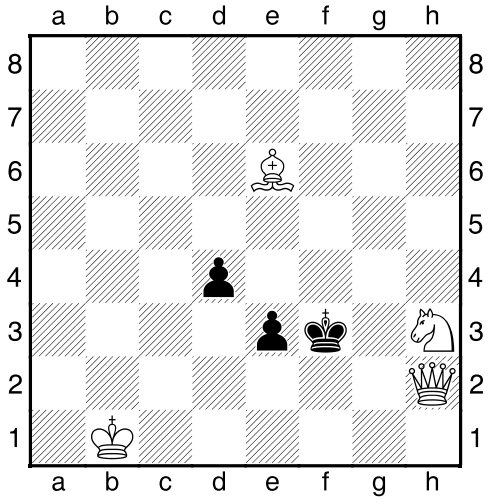

Bílý na tahu

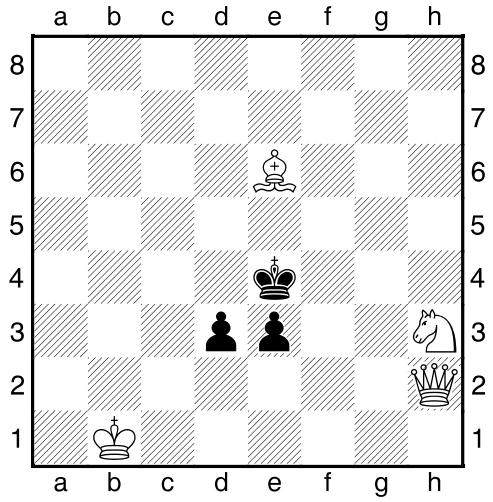

Bílý na tahu

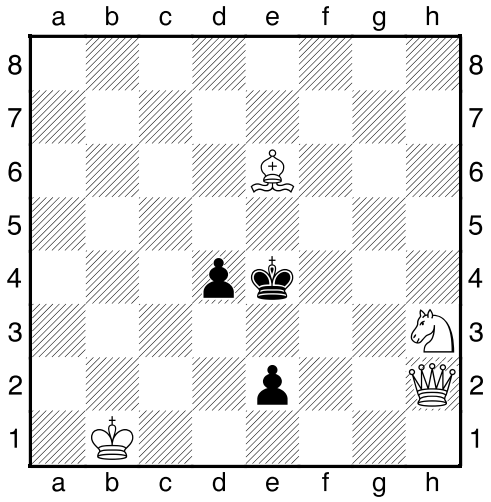

Bílý na tahu

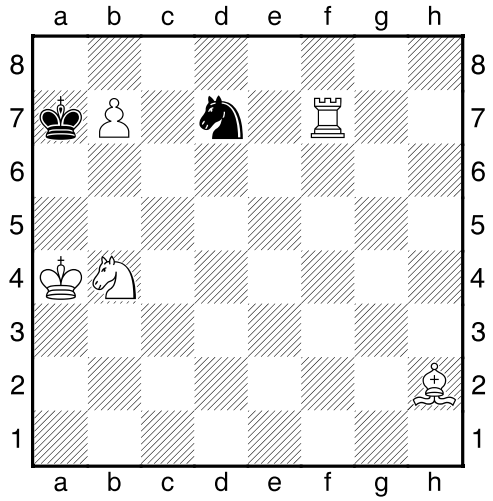

Bílý na tahu

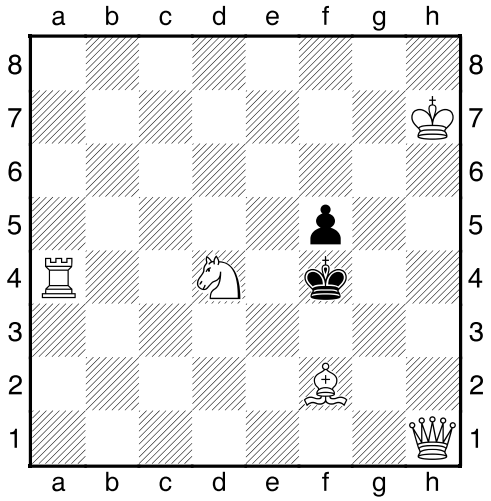

Bílý na tahu

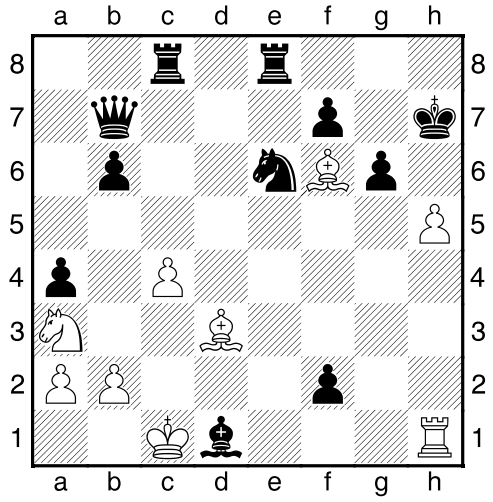

Bílý na tahu

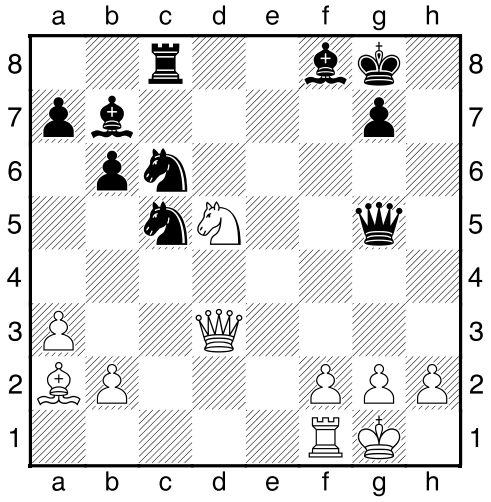

Bílý na tahu

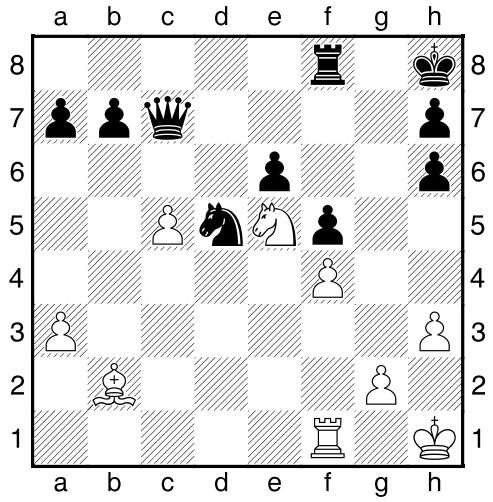

Černý na tahu

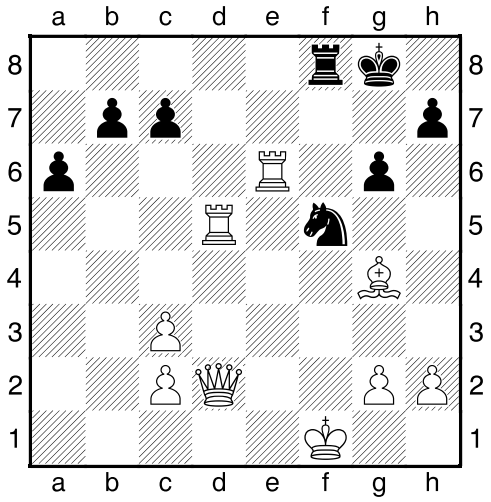

Černý na tahu

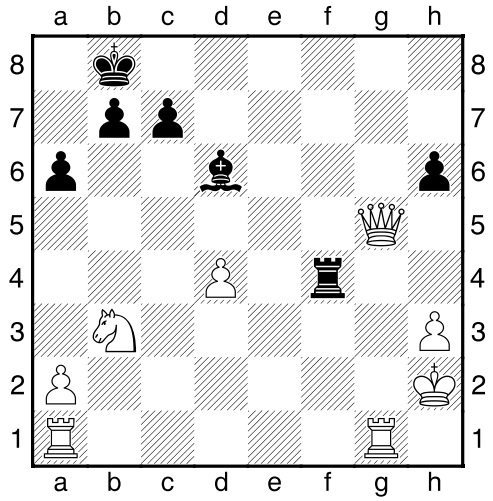

Černý na tahu

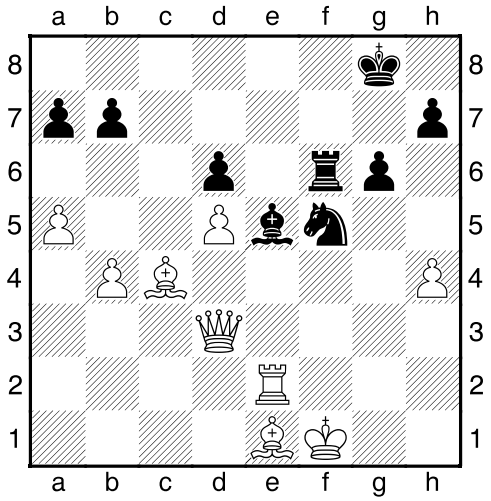

<u>My-Chess 37 (Lehké), 29.05.2023</u>
<u>Mezní pole</u>
(ŠK Biolek 007,x)

!!! Pod každý diagram napište první tah a jak partie dopadne !!!
(jako pomůcku máte vyznačena MP)
strana 3/3

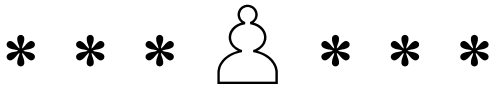

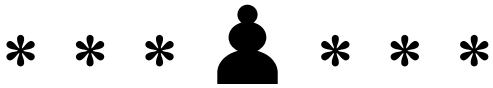

1.

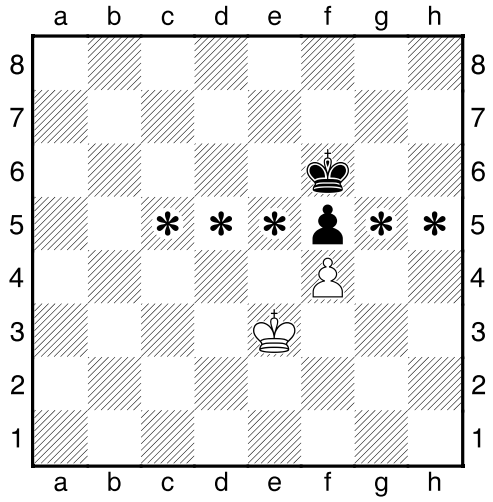

příklad Bílý na tahu

2.

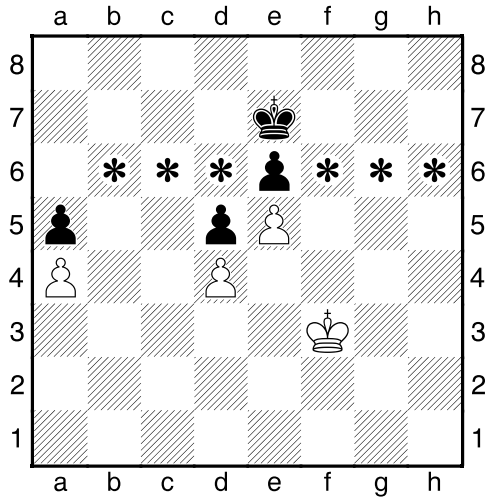

příklad Bílý na tahu

3.

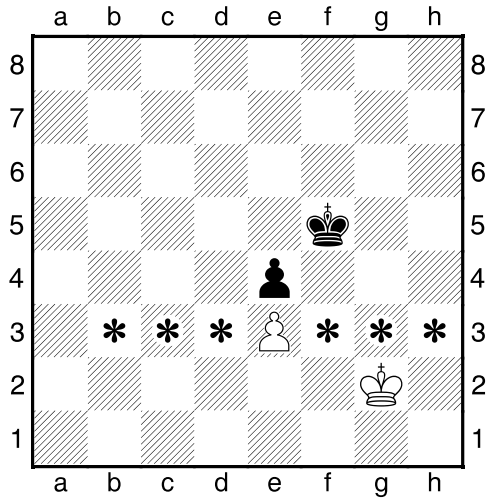

příklad Černý na tahu

4.

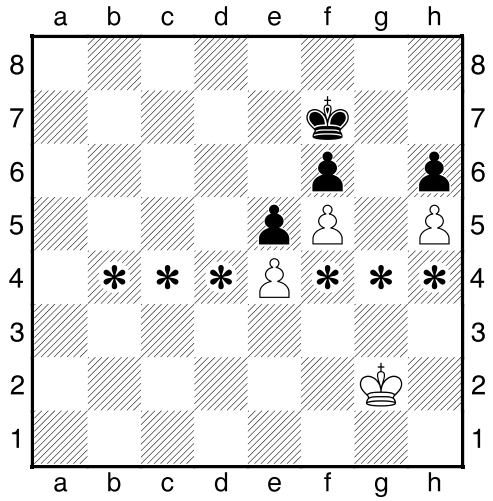

příklad Černý na tahu